Array Garden

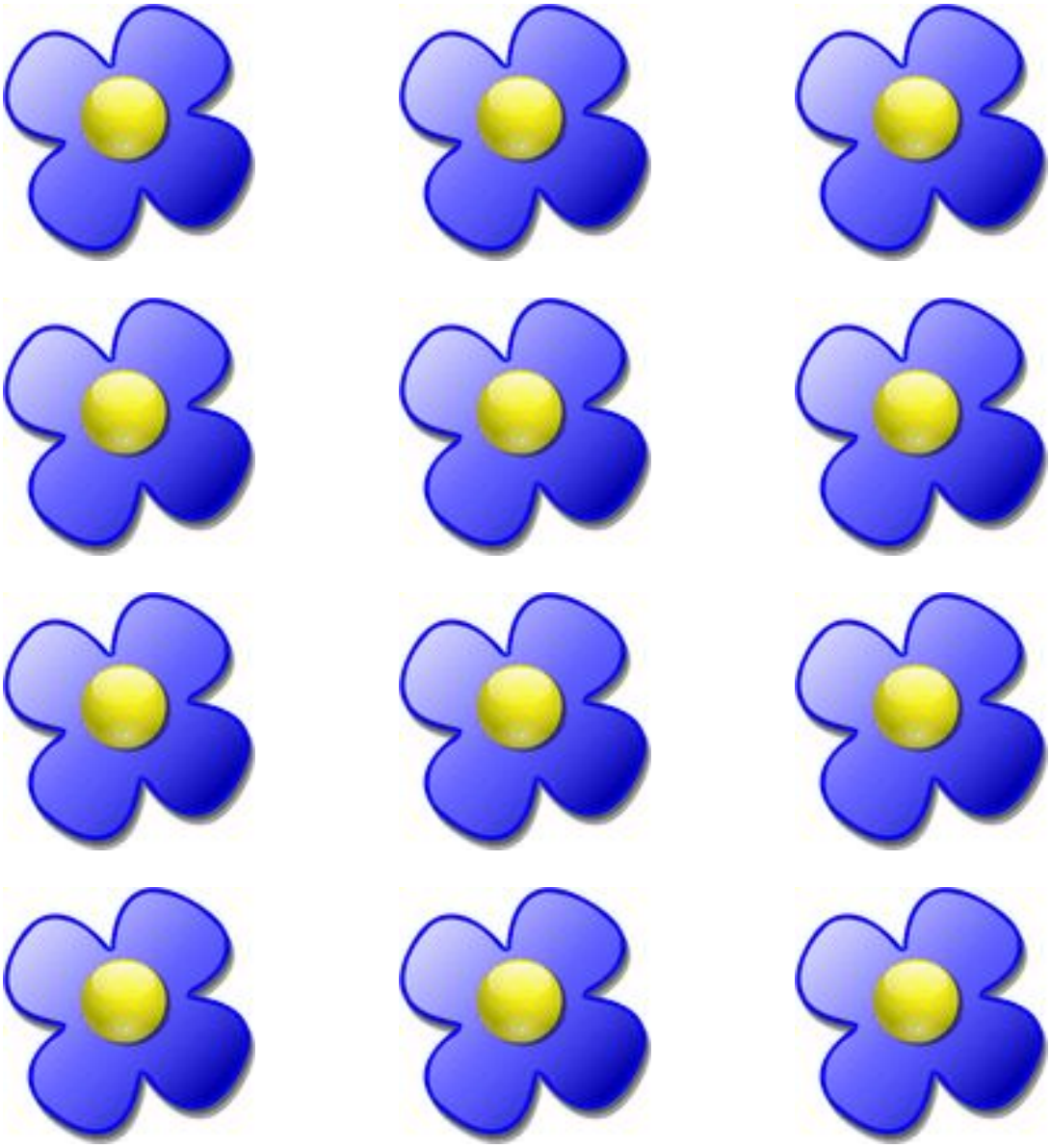

Name _____

© 2017 Clipartandcheverons

Tend your garden!

For each garden express the array

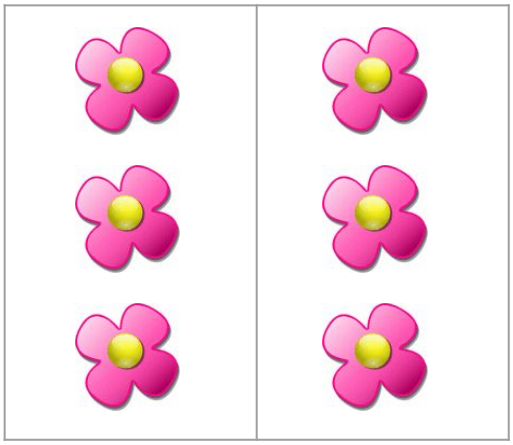

Garden Array: 2 x 3 = 6

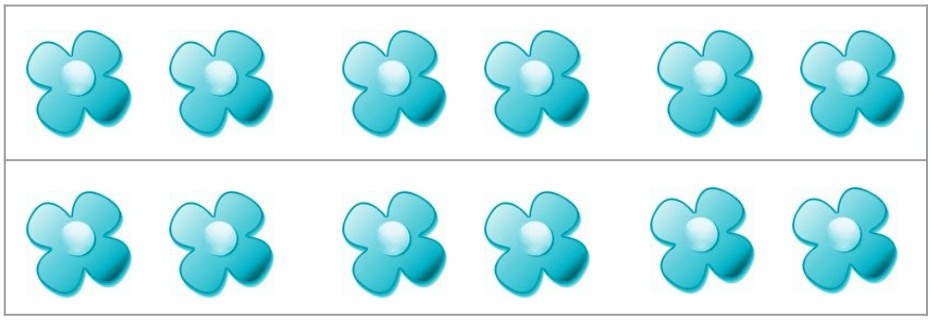

Garden Array: _____

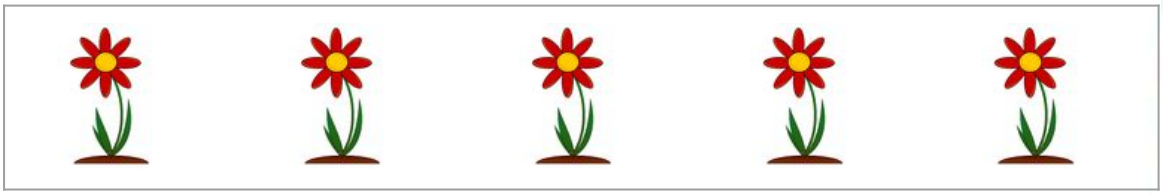

Garden Array: _____

© 2017 Clipartandcheverons

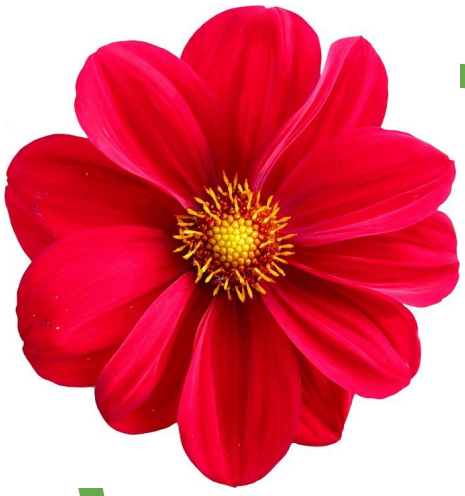

Explore My Garden

I have planted flowers and vegetables in my backyard. See how I created arrays out of the planter boxes!

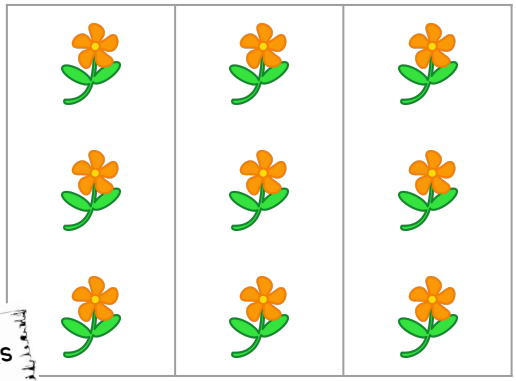

Marigolds

Garden Array: _____

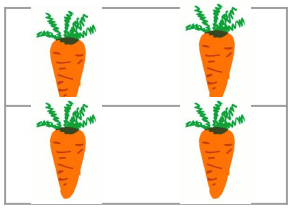

Carrots

Garden Array: _____

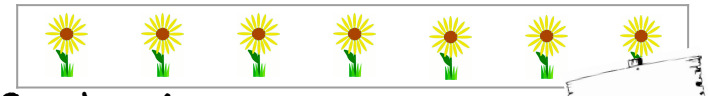

Daisies

Garden Array: _____

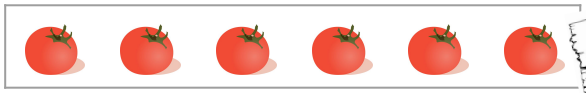

Tomatoes

Garden Array: _____

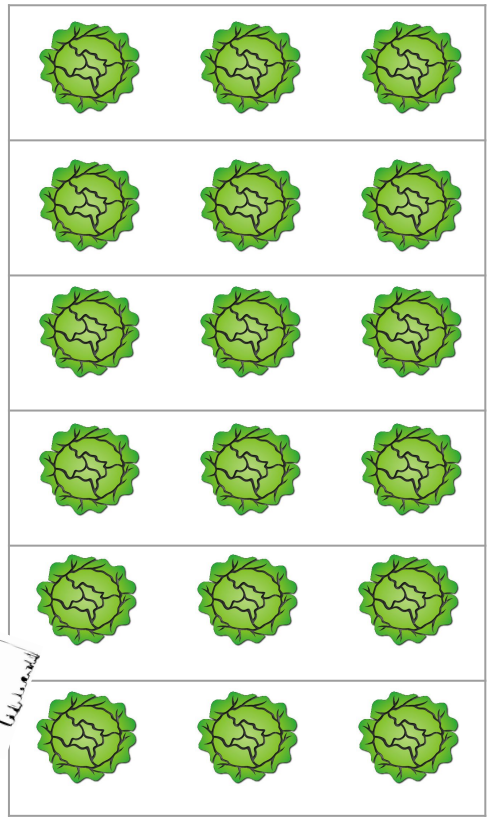

Lettuce

Garden Array: _____

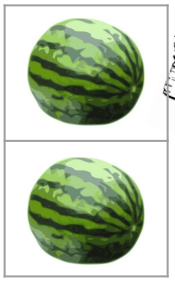

Watermelon

Garden Array: _____

© 2017 Clipartandcheverons

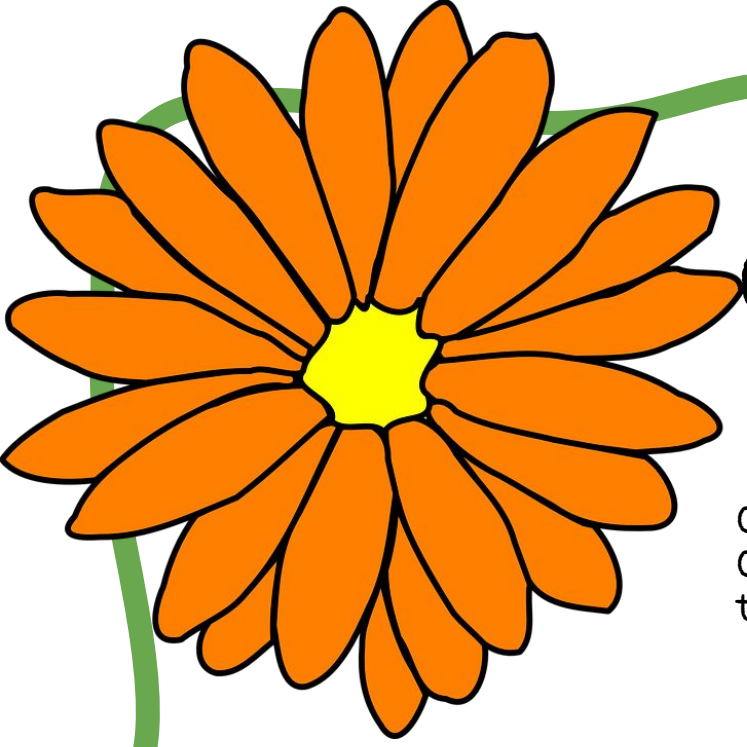

Create Your Own Garden

Create a garden of different flowers or vegetables. Create planter boxes to represent arrays. Label the type of flower/vegetable as well as the array.

© 2017 Clipartandcheverons

Show the Sum

Write the equation that represents the sum of the array.

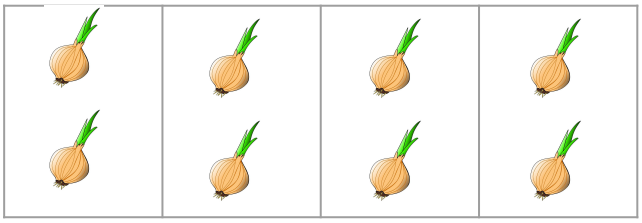

Garden Array Sum: 2+2+2+2=8

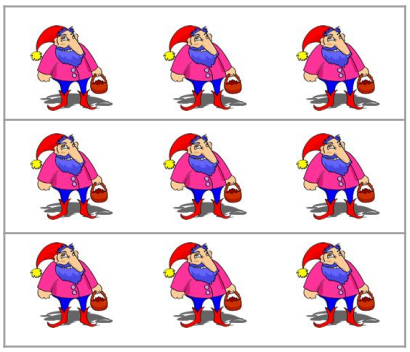

Garden Array Sum: _____

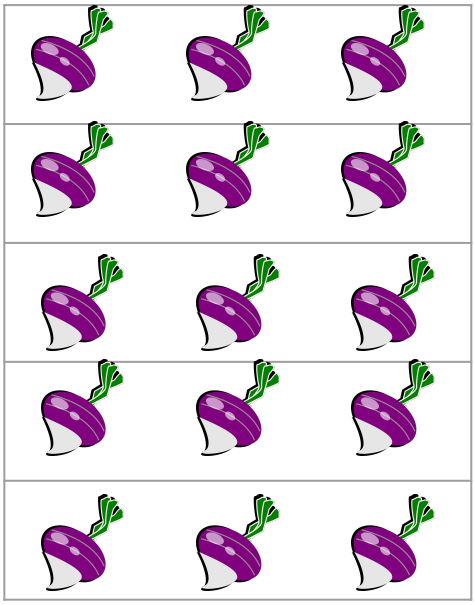

Garden Array Sum: _____

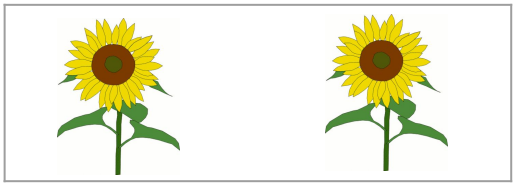

Garden Array Sum: _____

© 2017 Clipartandcheverons